Is It a Right Angle?

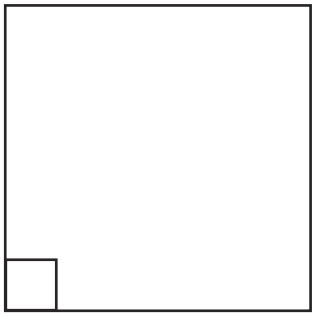

An angle is a measurement of a turn. They can be found where two lines meet.

A right angle is in the corner of a rectangle or square.

Look at the angles below. Decide whether each one is a **right angle**, **bigger than a right angle** or **smaller than a right angle**. Write down your answer on the line.

1. 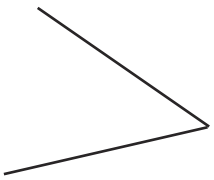 _____	2. 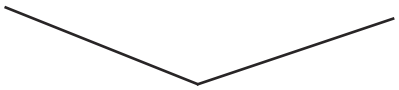 _____
3. 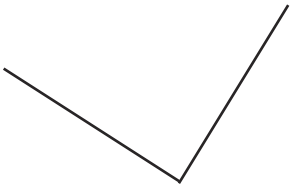 _____	4. 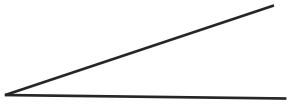 _____
5. 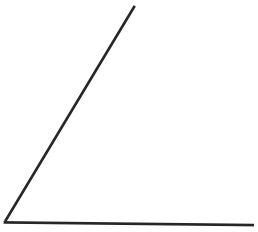 _____	6. 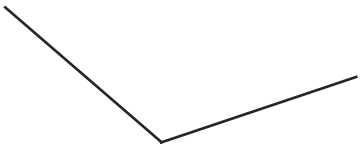 _____
7. 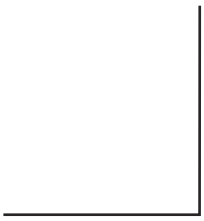 _____	8. 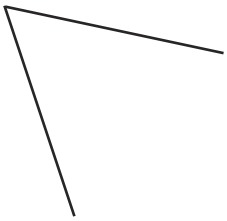 _____

Is It a Right Angle? **Answers**

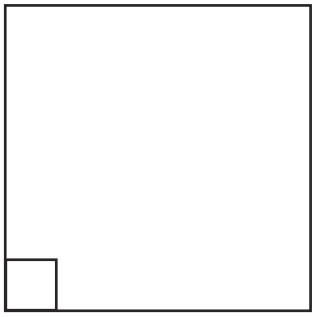

An angle is a measurement of a turn. They can be found where two lines meet.

A right angle is in the corner of a rectangle or square.

Look at the angles below. Decide whether each one is a **right angle**, **bigger than a right angle** or **smaller than a right angle**. Write down your answer on the line.

1. 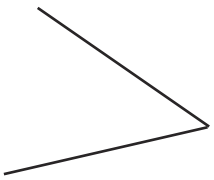 **smaller than a right angle**	2. 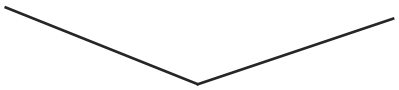 **bigger than a right angle**
3. 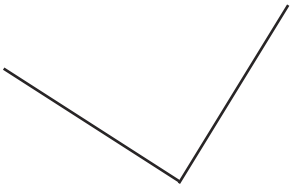 **right angle**	4. 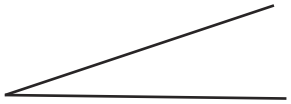 **smaller than a right angle**
5. 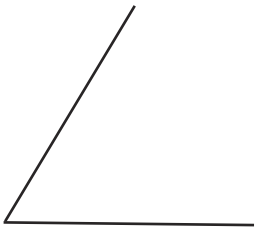 **smaller than a right angle**	6. 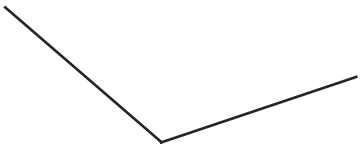 **bigger than a right angle**
7. 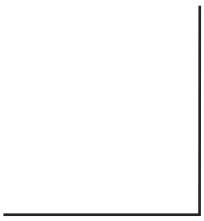 **right angle**	8. 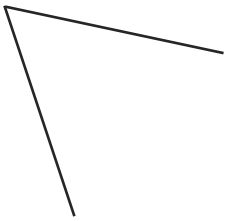 **smaller than a right angle**